# Size It Up

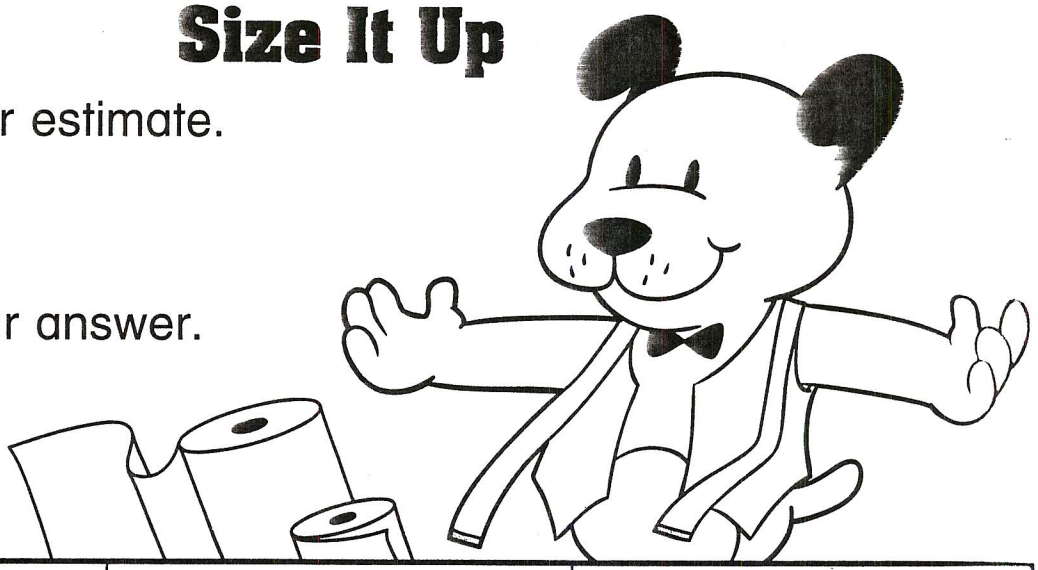

Write your estimate.
Measure.

Write your answer.

| Object | Estimate ? | Measure |
|---|---|---|
| 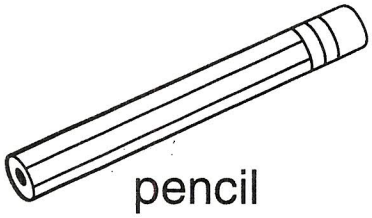 pencil | about _____ | about _____ |
| 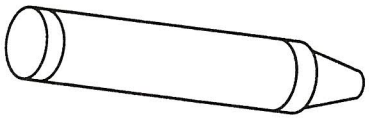 crayon | about _____ | about _____ |
| 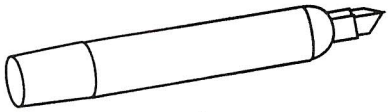 marker | about _____ | about _____ |
| 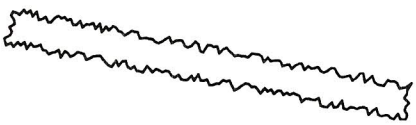 pipe cleaner | about _____ | about _____ |

©The Mailbox® • TEC42041 • Feb./Mar. 2009



**Note to the teacher:** Use with "Estimate and Measure" on page 273.

Name _____

Use linking cubes to measure these towers.

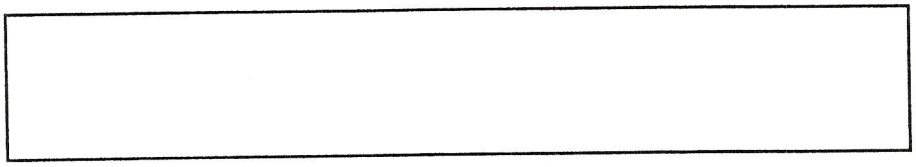

_____ cubes

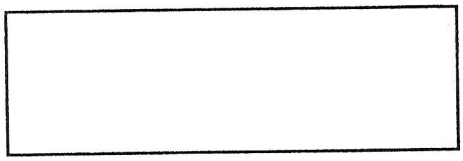

_____ cubes

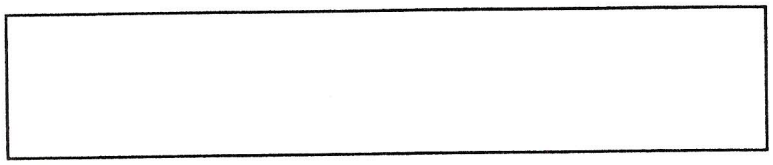

_____ cubes

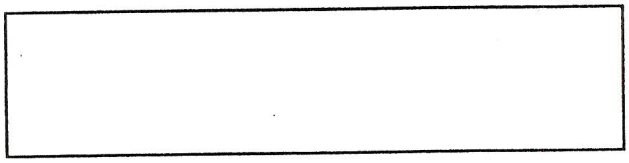

_____ cubes

Color the shortest tower green.
Color the longest tower red.

**Parent: Ask your child to use pennies to measure the lengths of household objects such as straws, pencils, books, and envelopes.**



Copyright by Saxon Publishers, Inc. and Nancy Larson.

Name _____

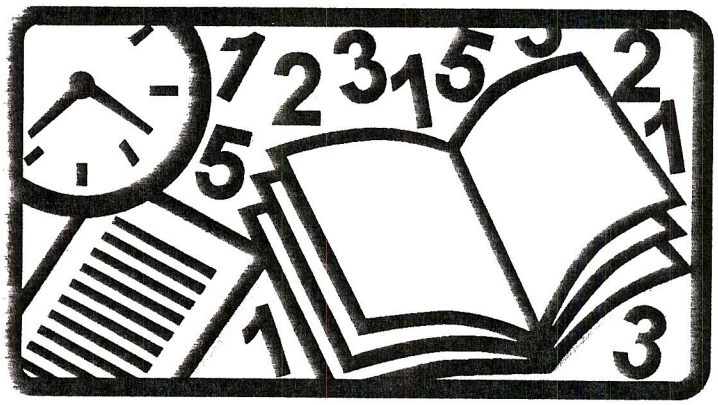

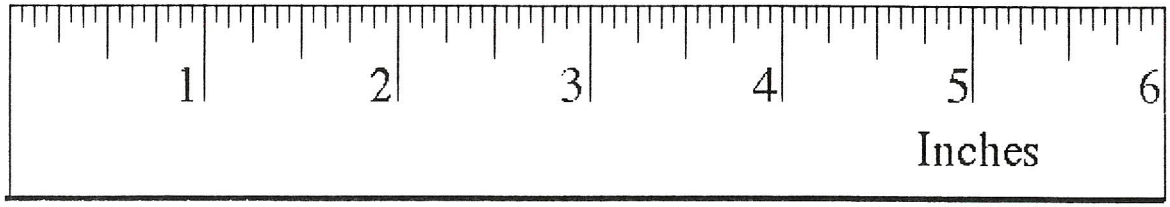

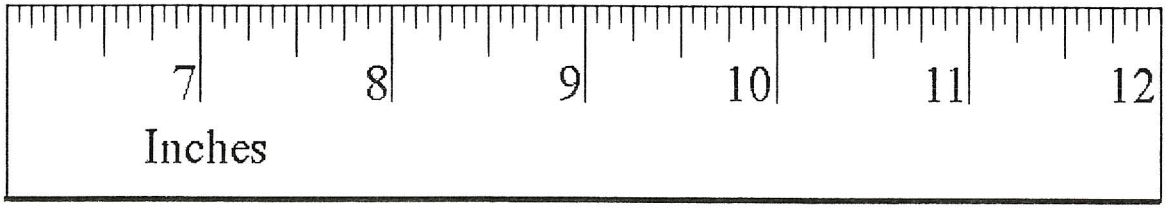

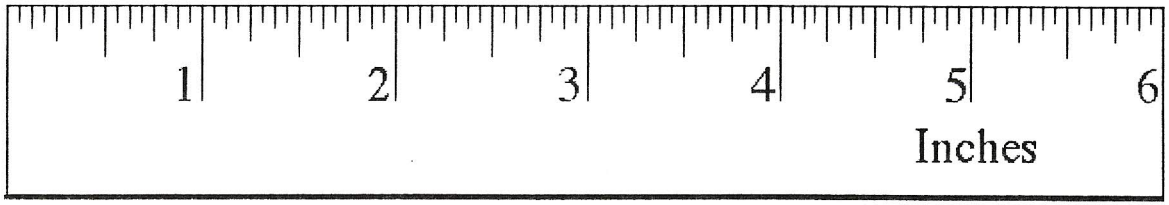

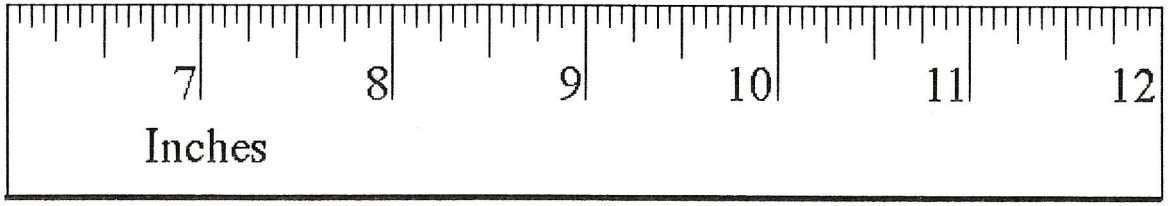

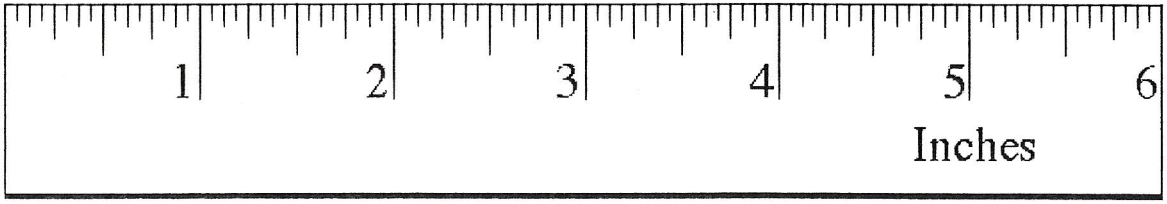

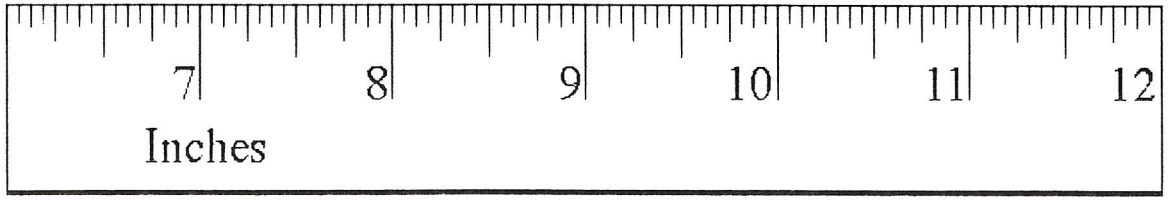

We use a ruler to measure the length of objects. It is fun to measure! Measure the length of these items found in your home. Use the ruler to measure each object below to the NEAREST inch.

1. What is the length of your toothbrush? _____ inches

2. What is the length of your foot? _____ inches

3. What is the length of the TV remote control? _____ inches

4. What is the length of a dinner fork? _____ inches

5. What is the length of a bar of soap? _____ inches

6. What is the length of your hand? _____ inches

7. What is the length of your pencil? _____ inches

8. What is the length of a hairbrush? _____ inches

1 2 3 4 5 6
Inches

7 8 9 10 11 12
Inches

1 2 3 4 5 6
Inches

7 8 9 10 11 12
Inches

1 2 3 4 5 6
Inches

7 8 9 10 11 12
Inches

Name _____

Measurement
Weight

# More Chores!

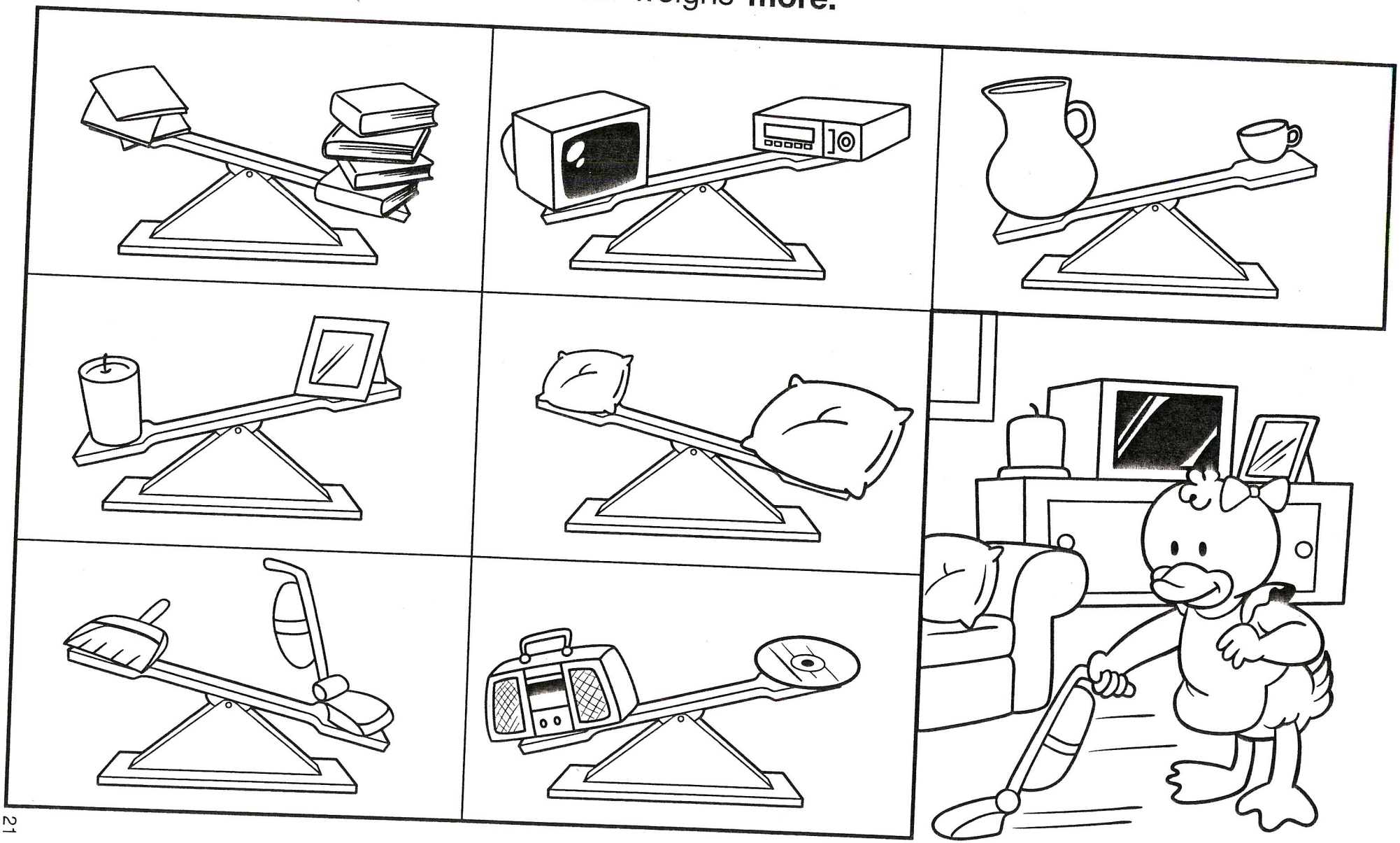

Color the item in each box that weighs **more.**

©The Mailbox® • *Teacher's Helper*® • TEC45036 • April/May 2008

Name: _____ Date: _____

# MEASUREMENT

***Directions:*** *Write the number of pounds that are shown on each scale.*

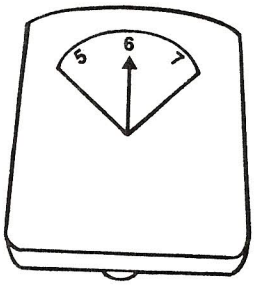


6 pounds

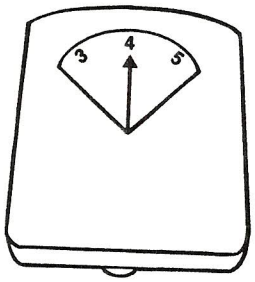


___ pounds

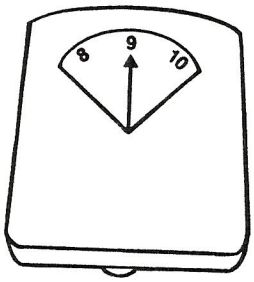


___ pounds

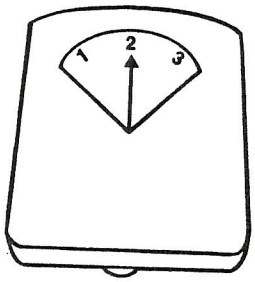


___ pounds

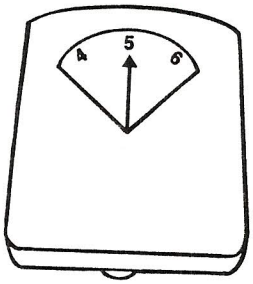


___ pounds

Name: _____ Date: _____

# MEASUREMENT

***Directions:*** *Write the number of degrees each thermometer shows.*

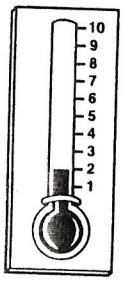


2 degrees

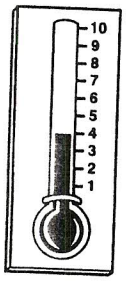


_____ degrees

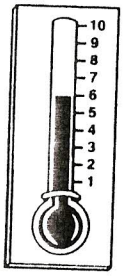


_____ degrees

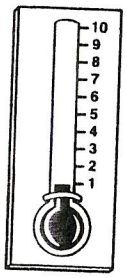


_____ degree

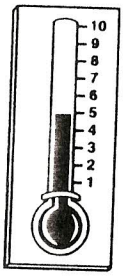


_____ degrees

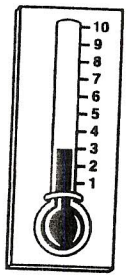


_____ degrees

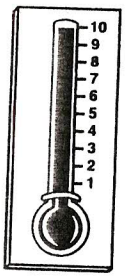


_____ degrees

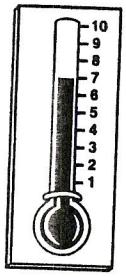


_____ degrees

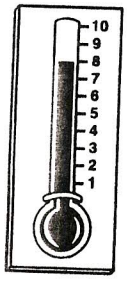


_____ degrees

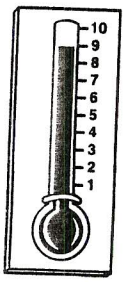


_____ degrees

Name: _____ Date: _____

# MEASUREMENT

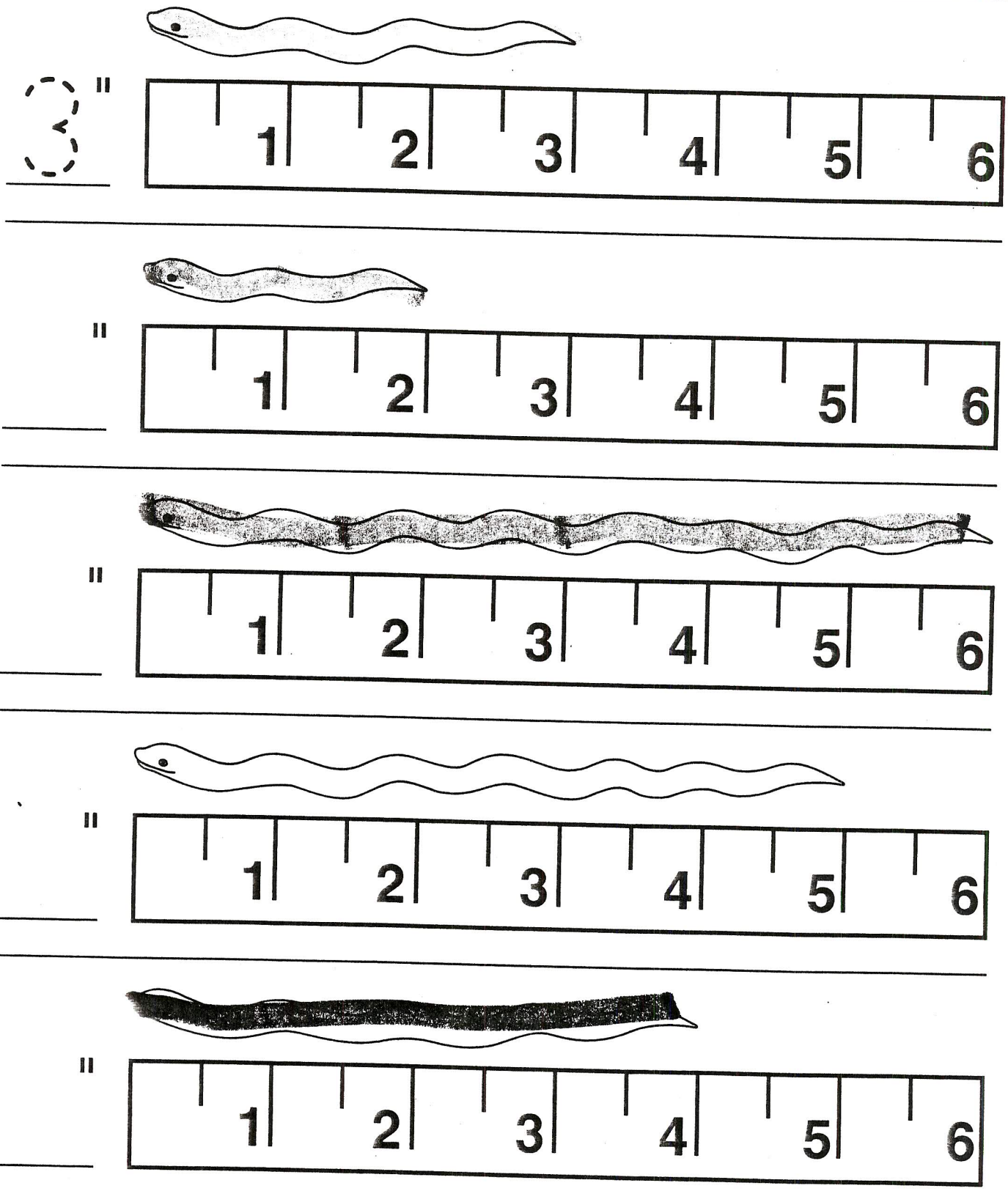

***Directions:*** *Write how many inches long each worm is.*

Name _____ Date _____

# How Do You Measure...

Match the correct measuring tool with the item that needs to be measured.

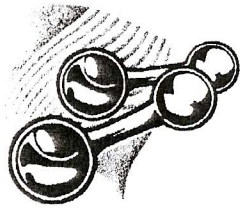

measuring spoons

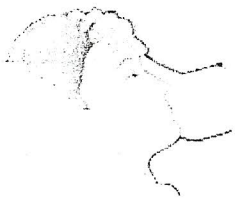

a sick child

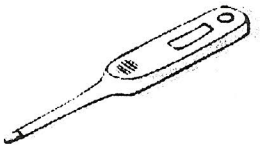

thermometer

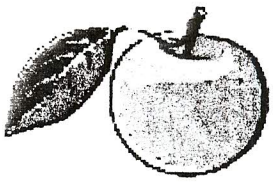

a bag of apples

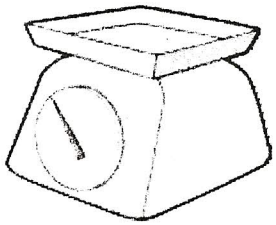

small scale

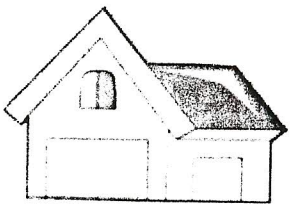

the length of a house

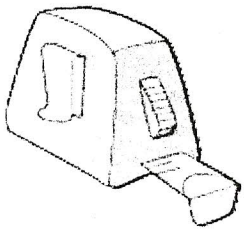

tape measure

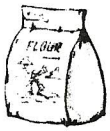


flour for a recipe

©2004abcteach.com

Name _____ Date _____

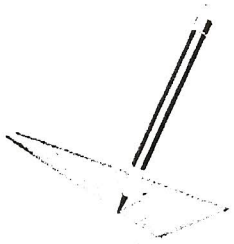

12-inch ruler

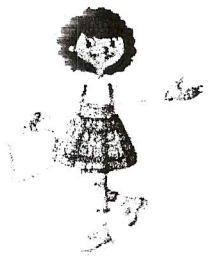

the weight of a person

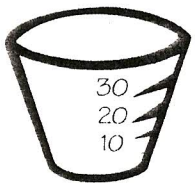


liquid measuring cup

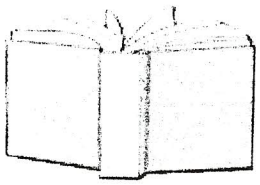

the length of a book

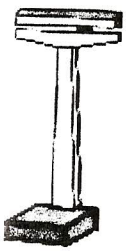

scale

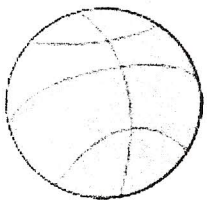

the circumference of a basketball

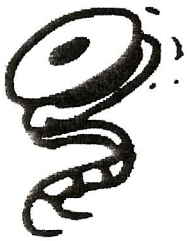

measuring tape

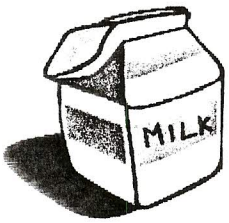


milk for a recipe

©2004abcteach.com