Name _____ **Problem Solving**

K.14

MAKING AND USING GRAPHS

Show how many on the graph.

5 cows 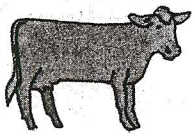

2 chicks 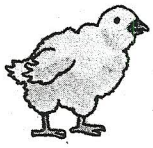

7 horses 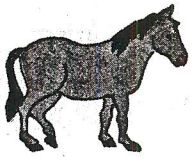

6 pigs 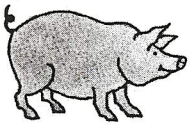

1 sheep 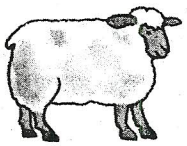

4 ducks 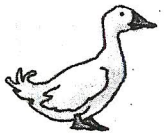

Animals on the Farm

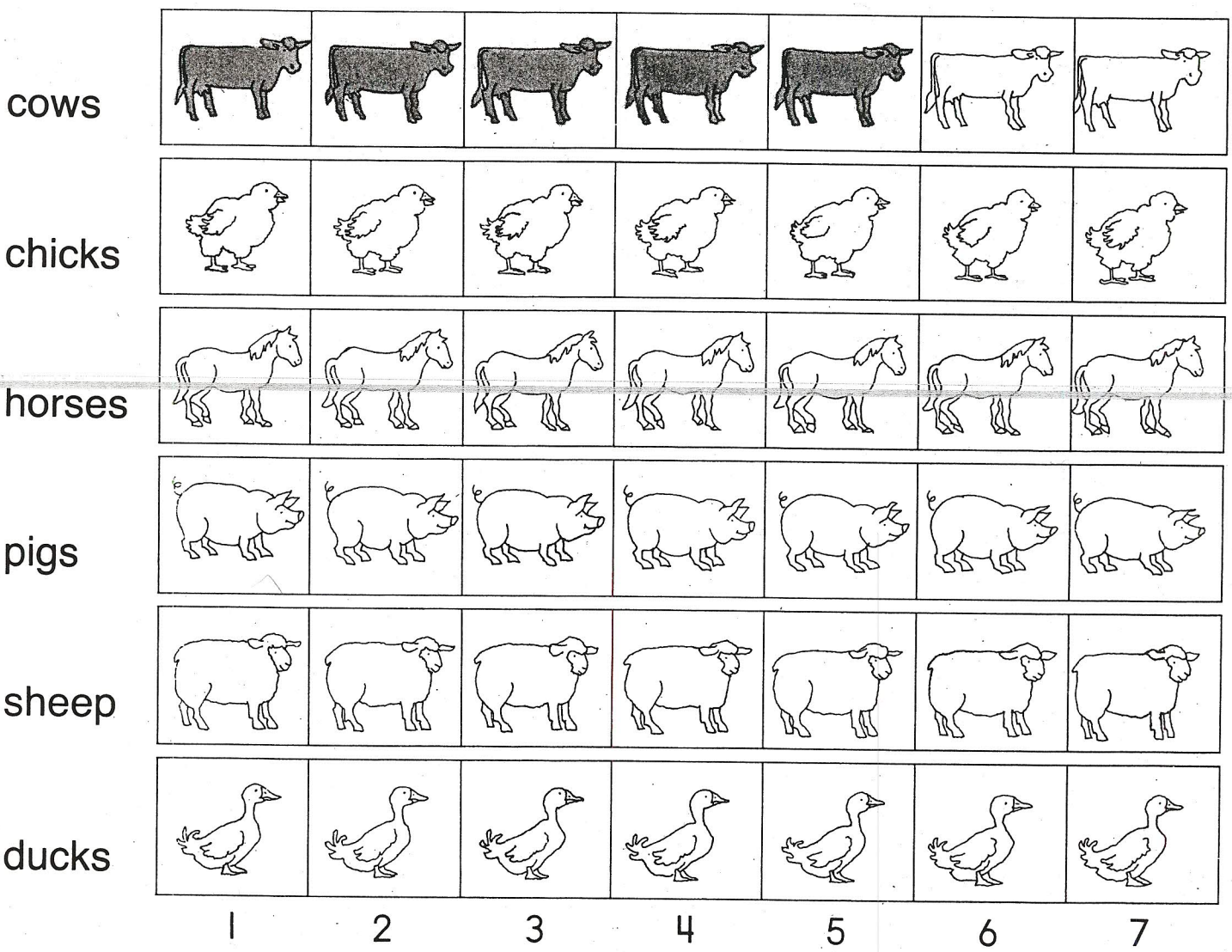

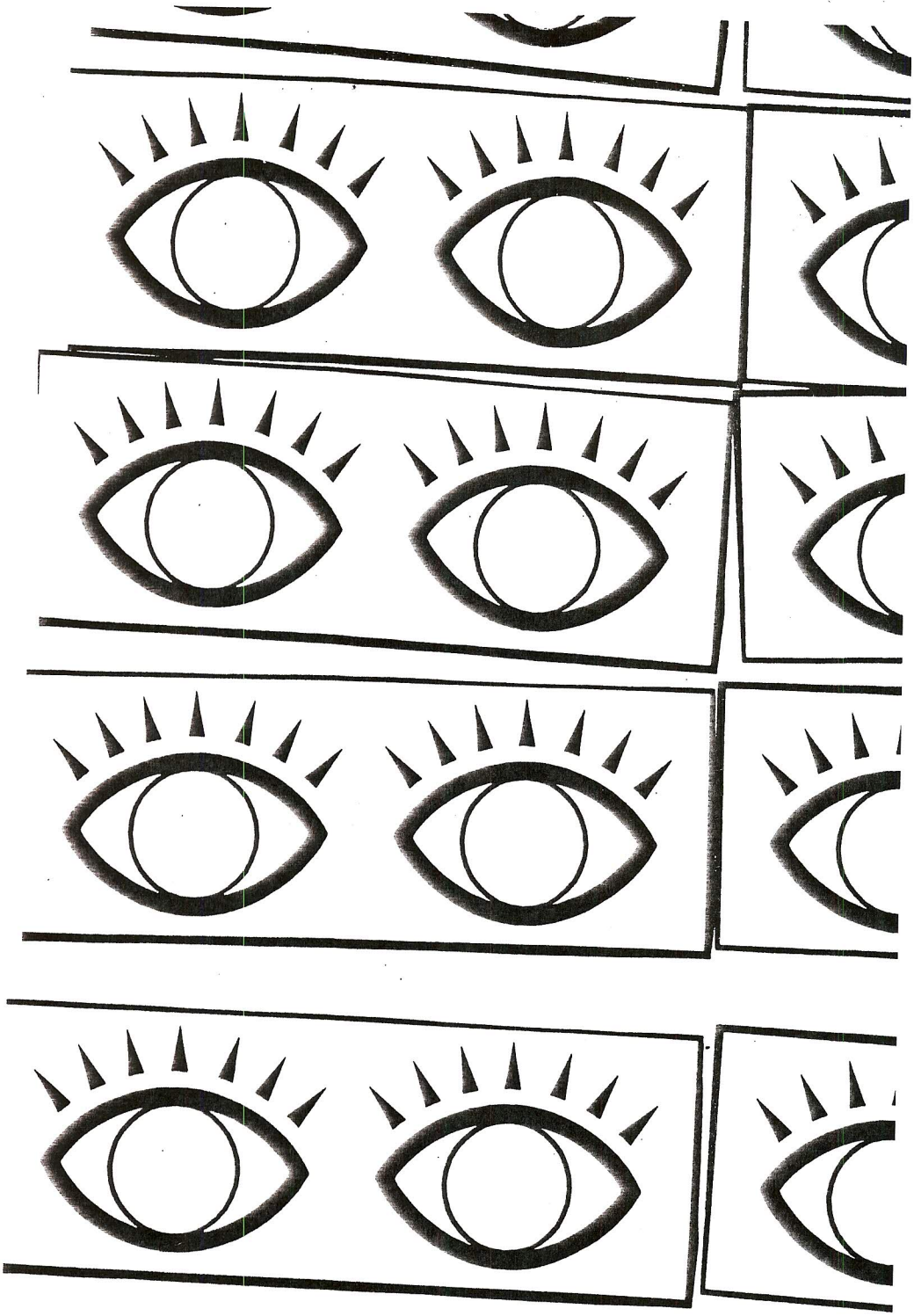

Read the graph and answer the questions.

12

K.14

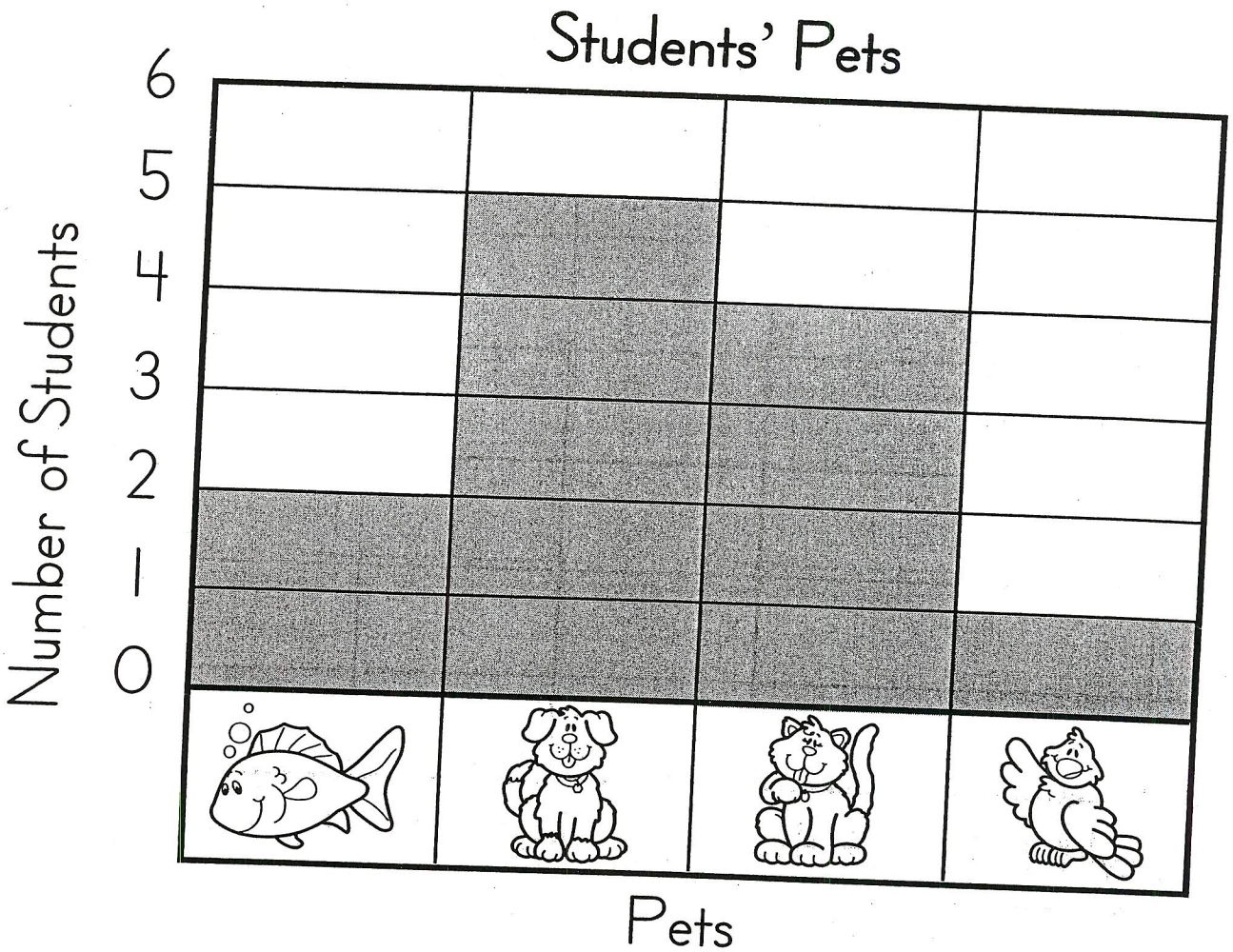

1. How many students have a cat? _____

2. How many students have a fish? _____

3. How many students have a dog? _____

4. How many students in all have pets? _____

Name _____ K.14

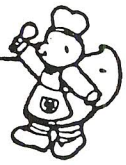

The Turkey Hunt

Count the pictures and fill in the graph. Color a box for each picture. The first column is done for you.

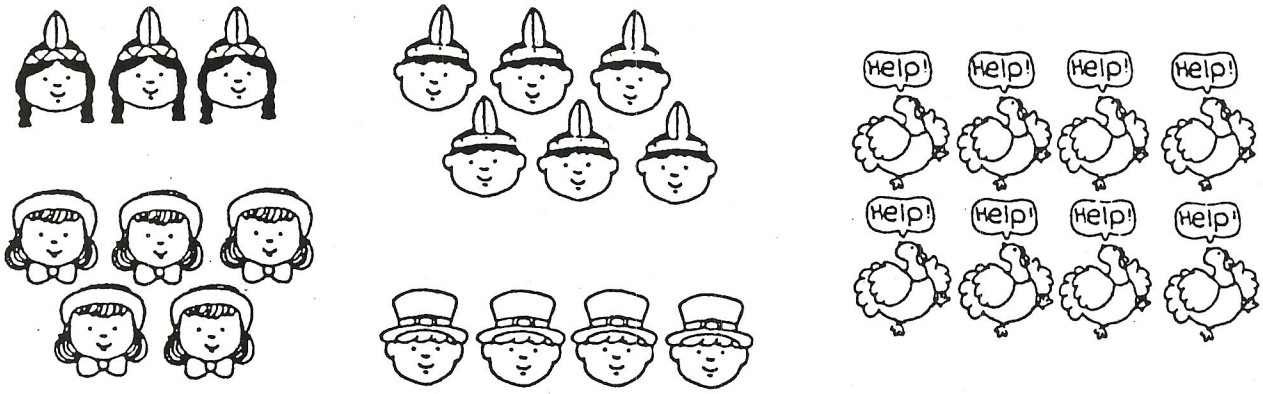

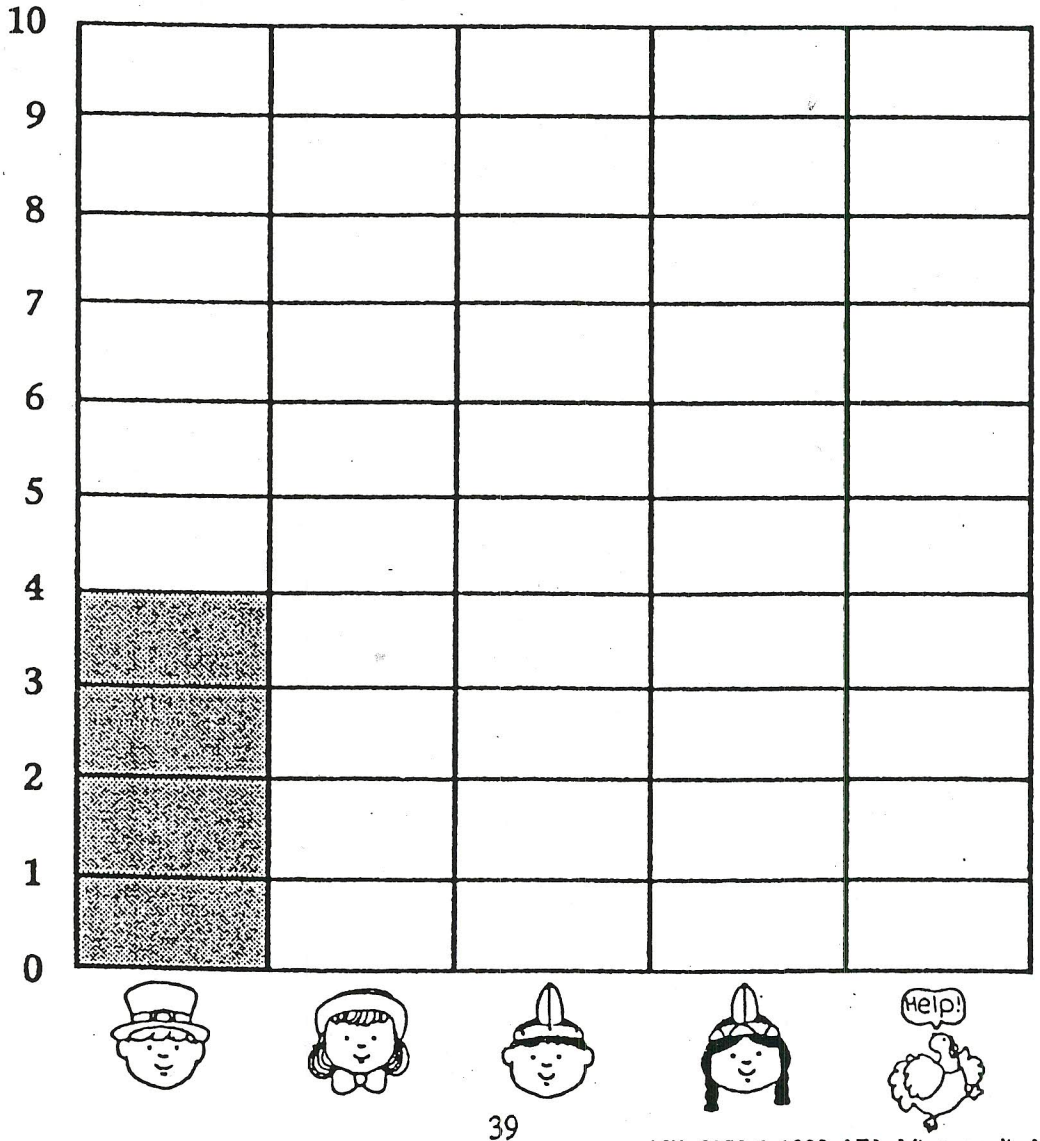

ATA 2870 © 1992, ATA, Minneapolis, MN Made in U.S.A.

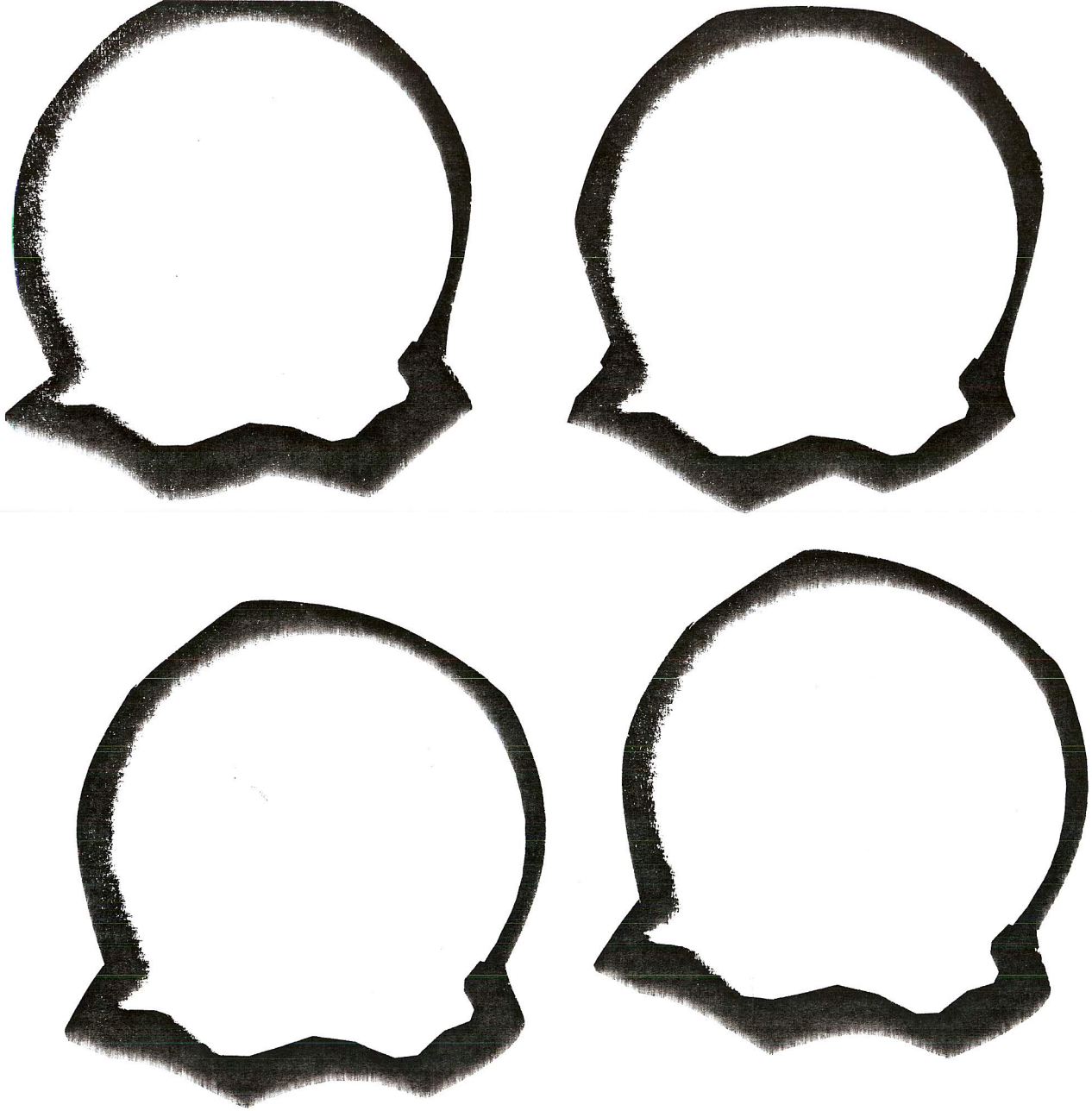

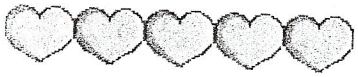

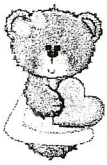

Candy Heart Graphing

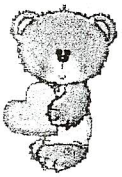

Name: _____

10							
9							
8							
7							
6							
5							
4							
3							
2							
1							
Number Of Hearts	White	Purple	Green	Yellow	Orange	Pink	Brown

Fri. CW

Name _____

JELLY BEANS

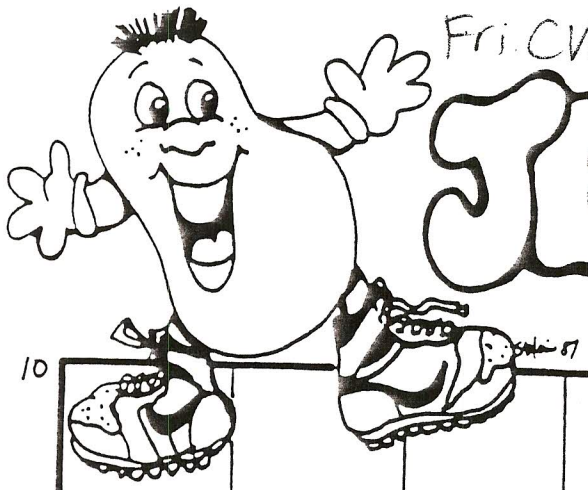

	red	orange	yellow	green	purple	pink	white	black
10								
9								
8								
7								
6								
5								
4								
3								
2								
1								
0								

© 1987 AIMS Education Foundation

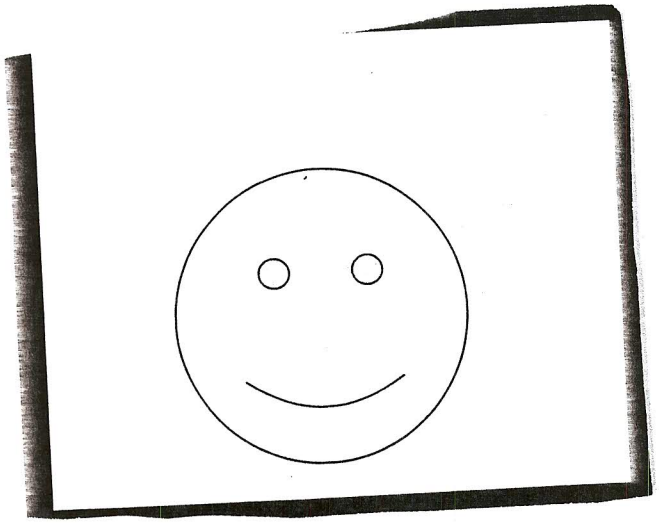

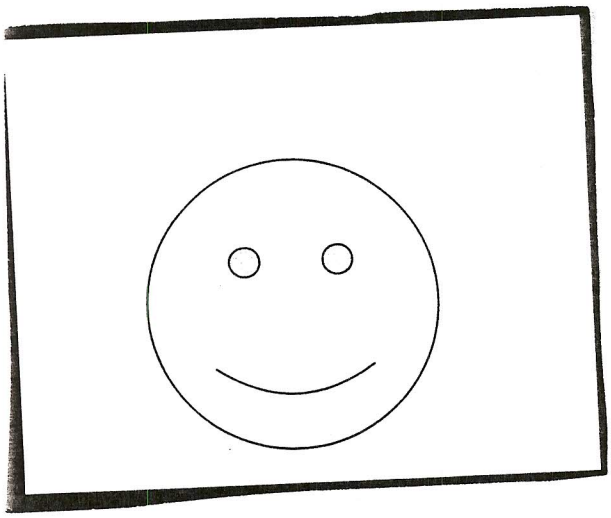

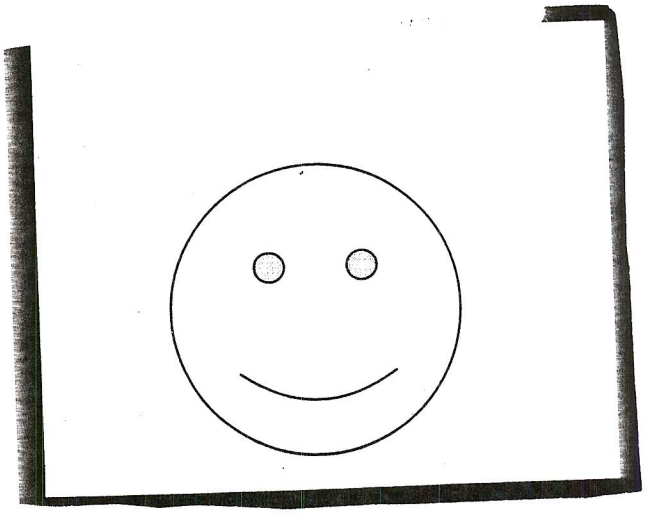

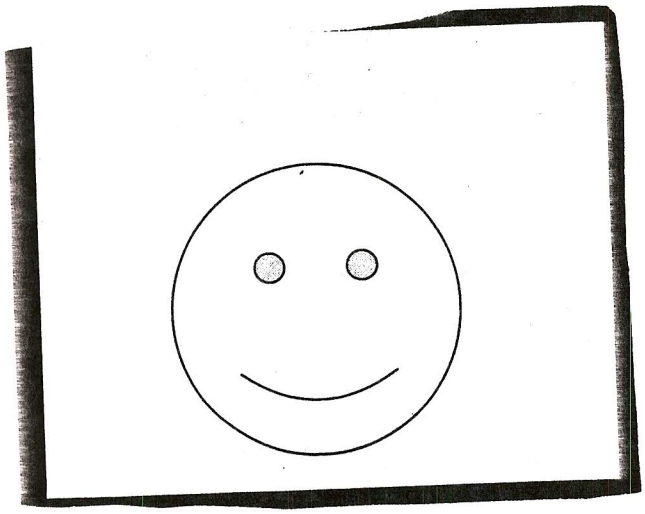

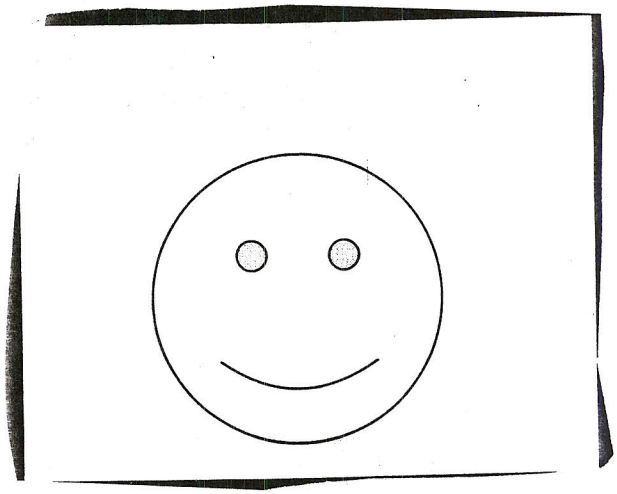

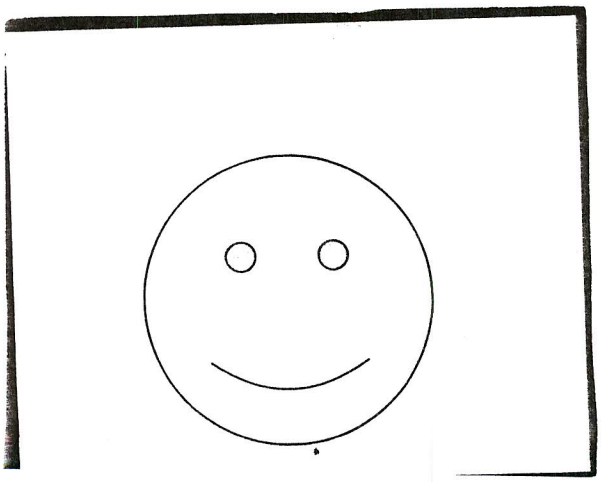

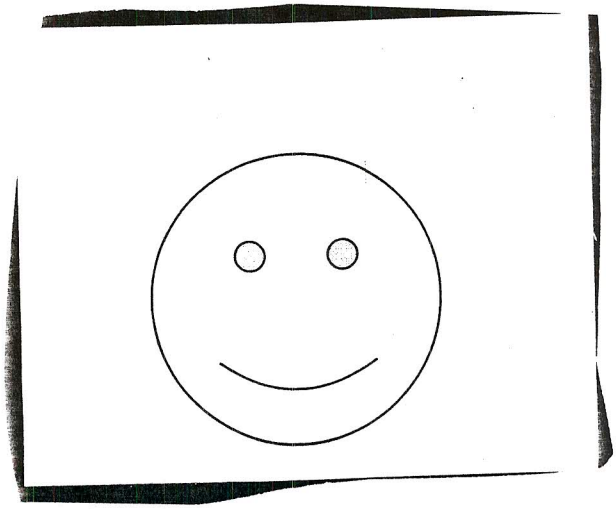

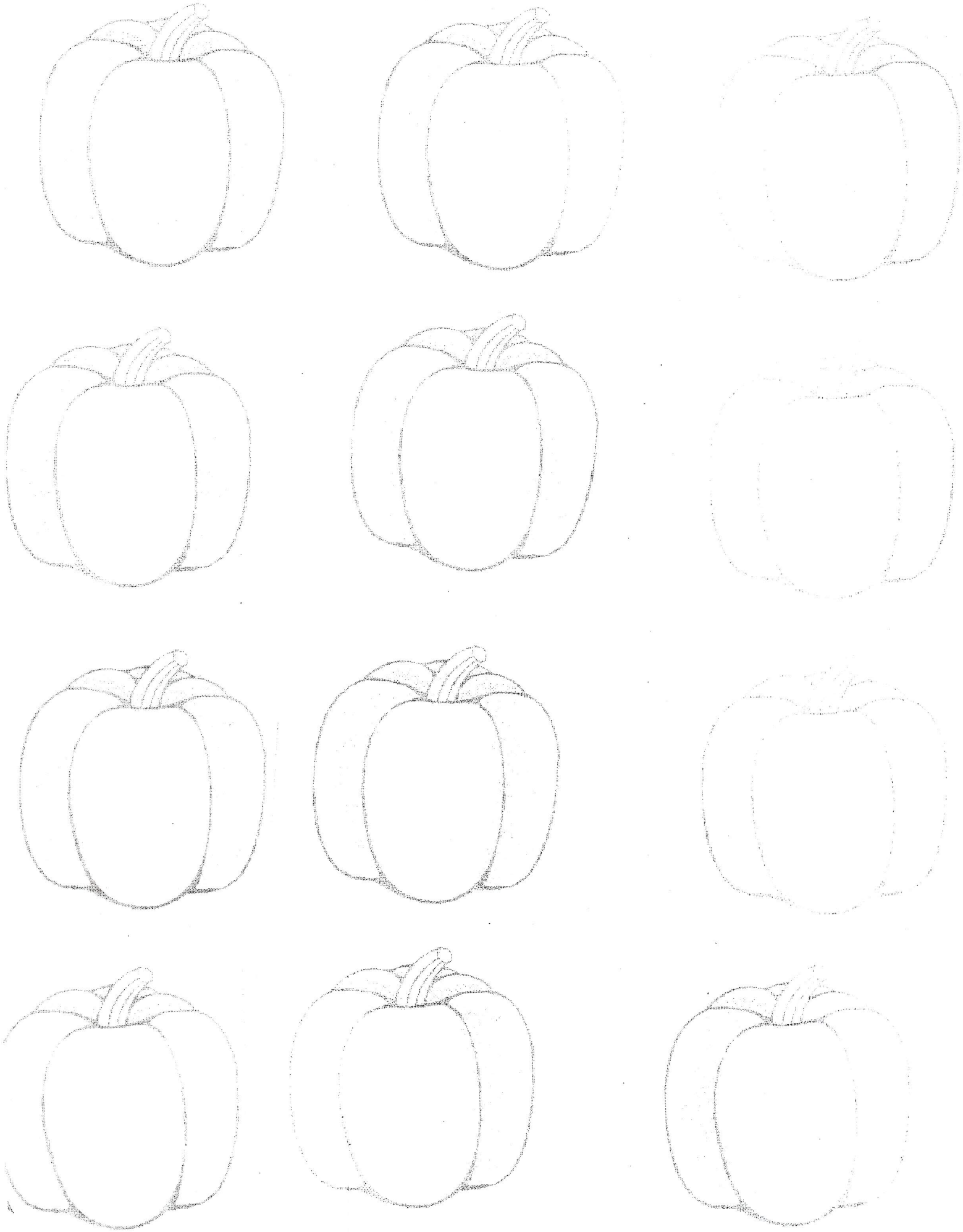

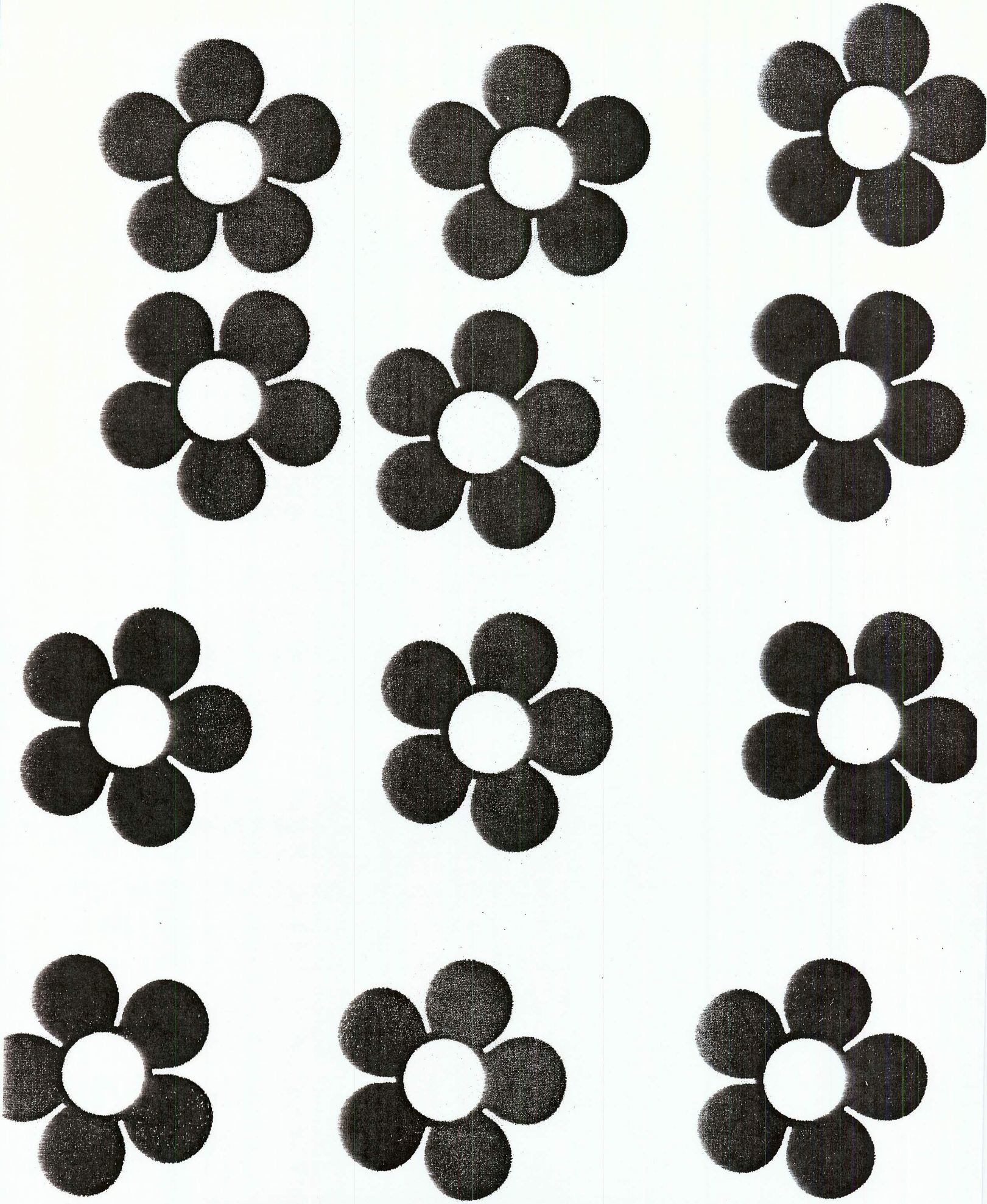

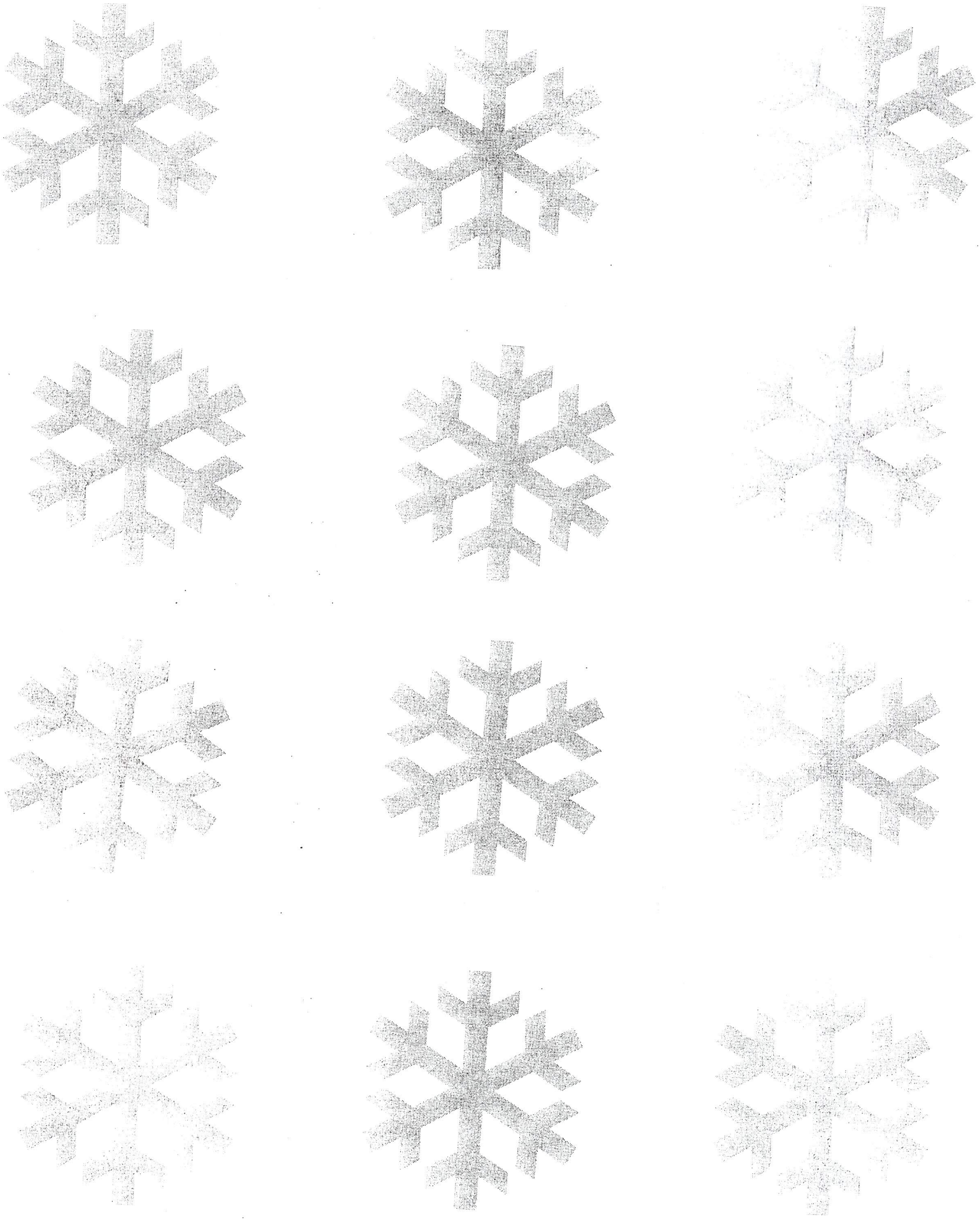

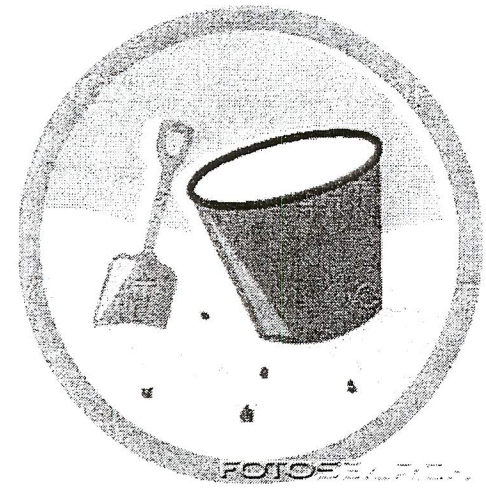
FOTOSEARCH
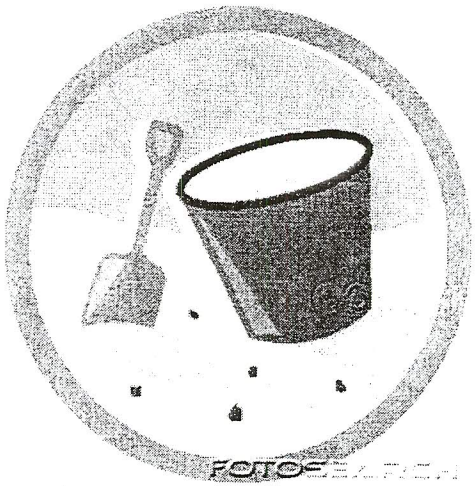
FOTOSEARCH
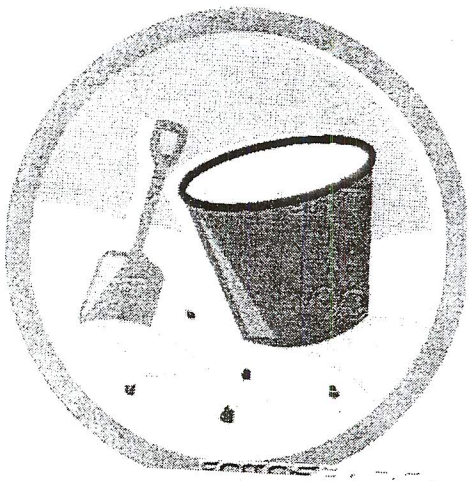
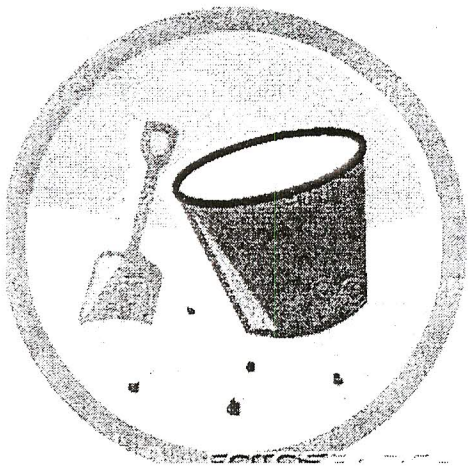
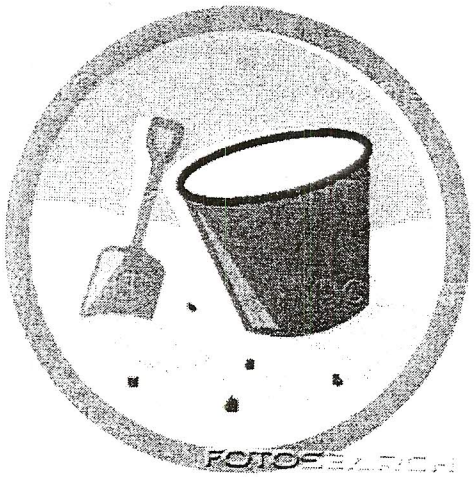
FOTOSEARCH
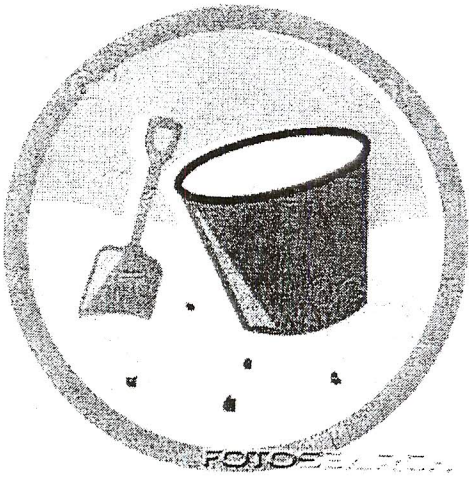
FOTOSEARCH
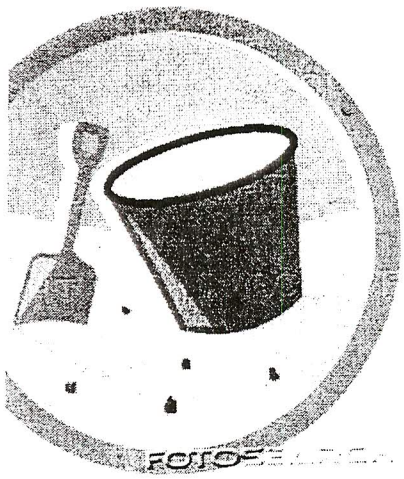
FOTOSEARCH
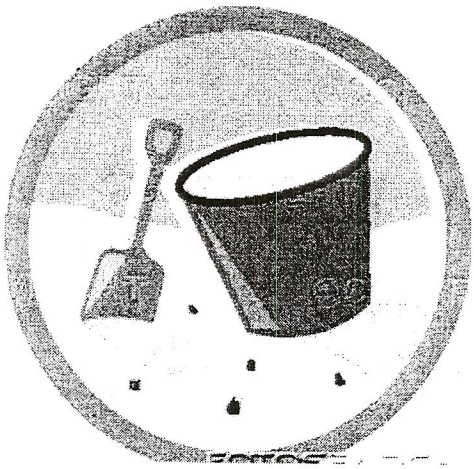
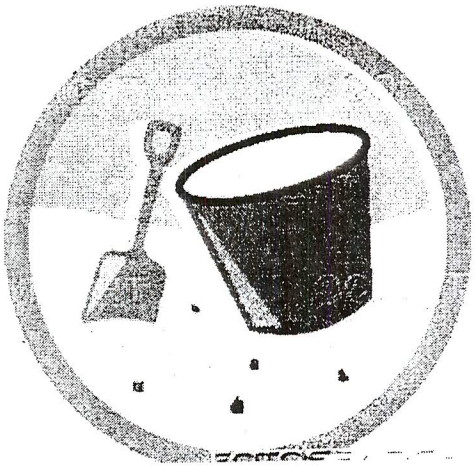