How Tall Are They?

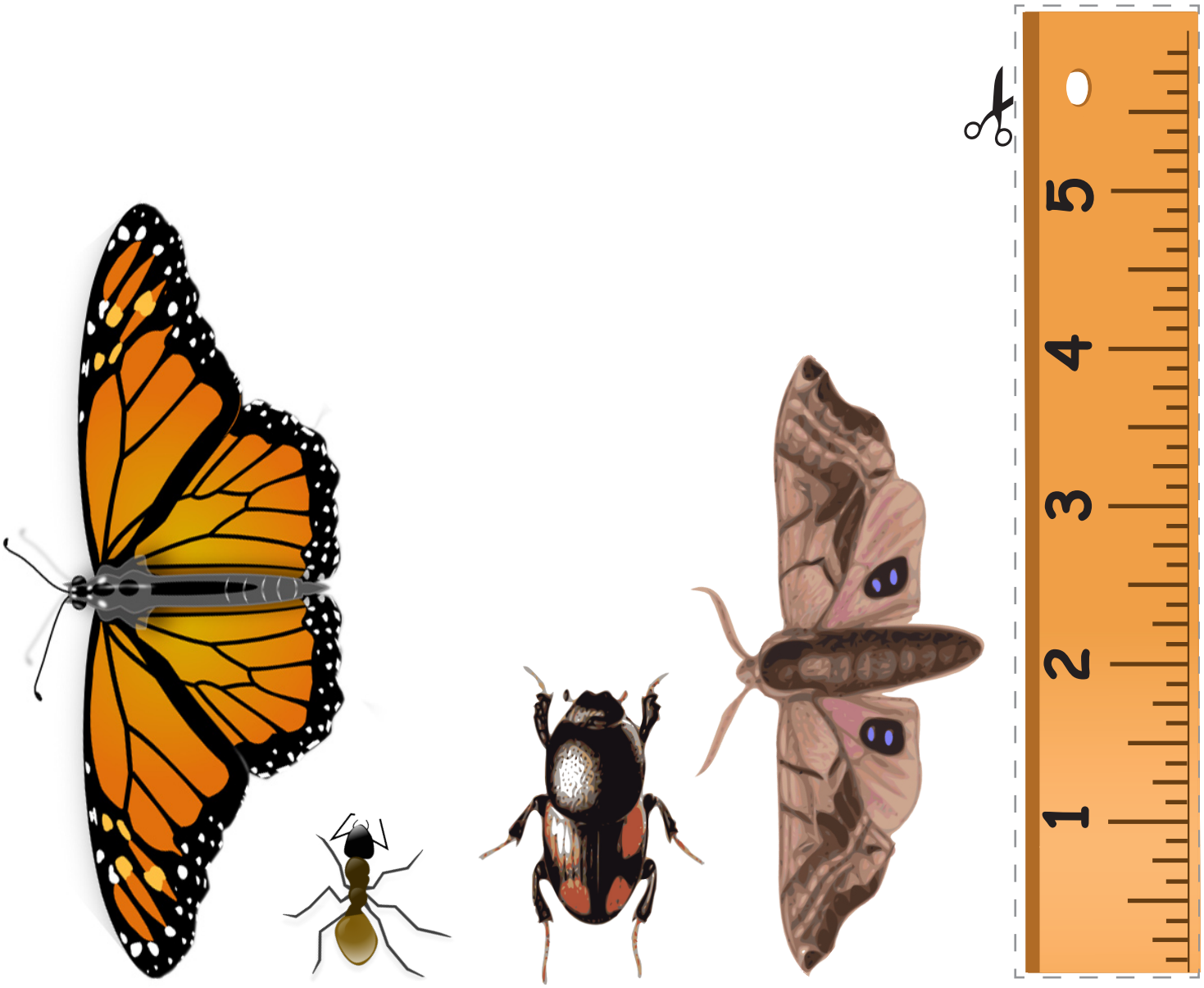

Cut out the ruler, measure each insect, then write how many inches tall it is.

5

education.com Copyright © 2010-2011 by Education.com